Math 125 - Graphing Worksheet - LINES page 2

Graph the lines given using each of the 3 approaches given on the worksheet.

(1)

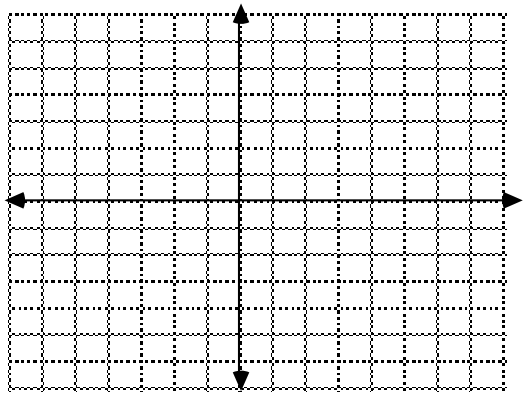

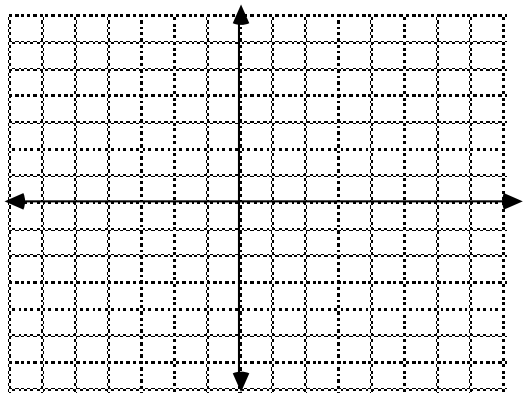

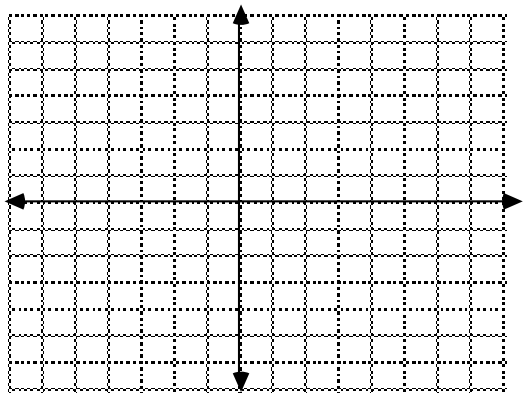

$5X - 3Y = 15$

(2)

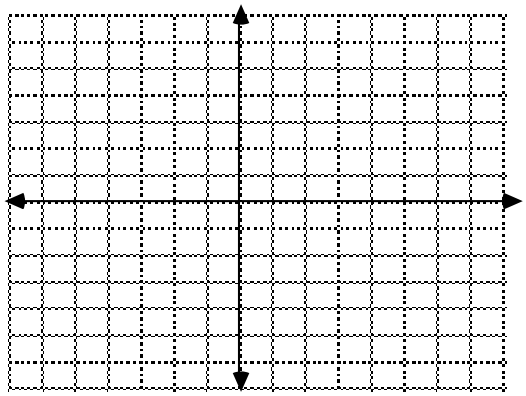

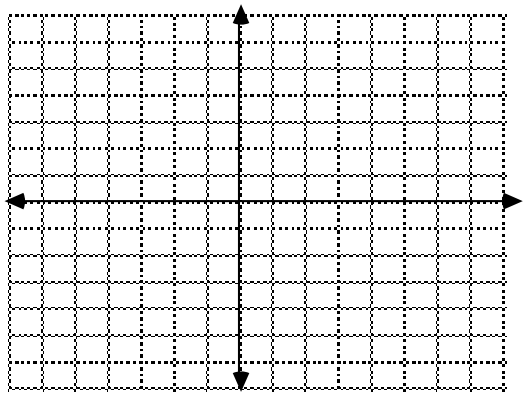

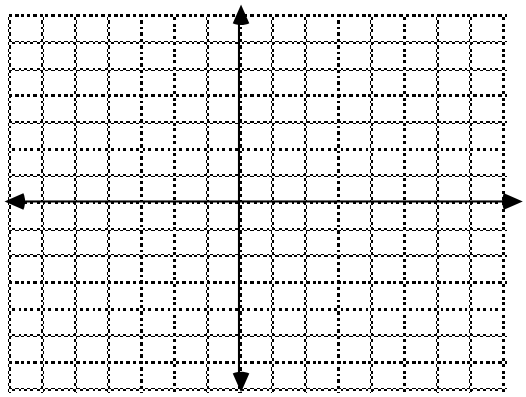

$6X + 2Y = 1$

(3)

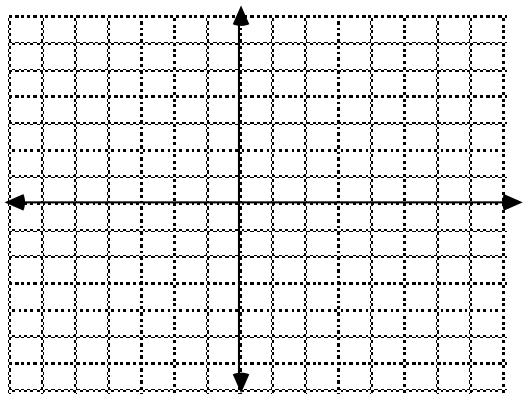

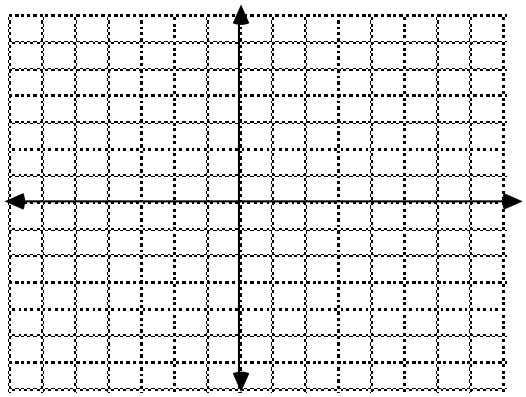

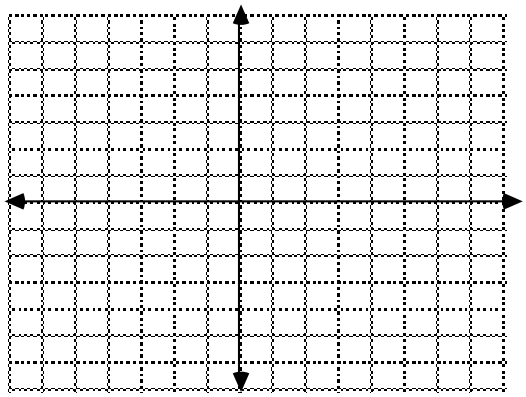

$X - 4Y = 0$